Fraction challenge cards

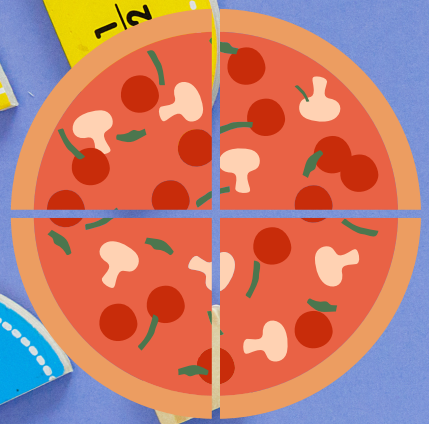

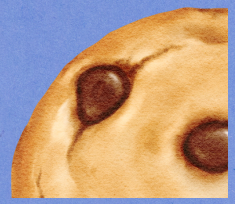

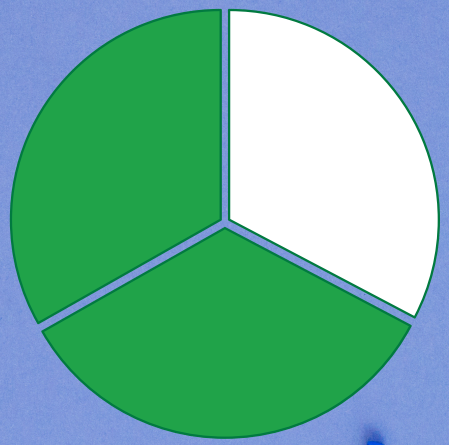

$\frac{3}{4}$

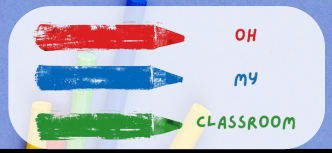

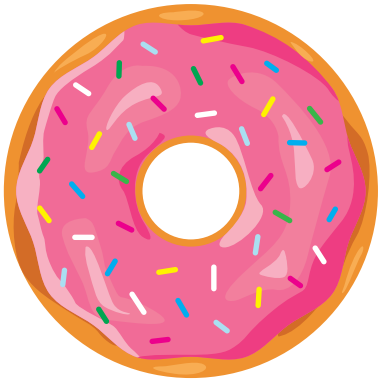

Cut a donut in half. How many pieces do you have?

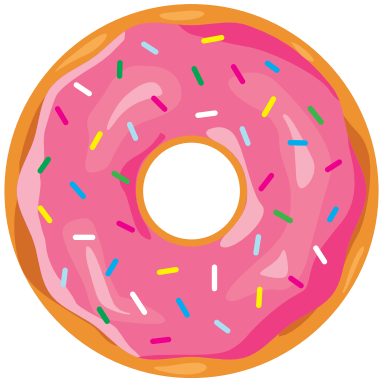

Cut a donut into quarters. How many pieces do you have?

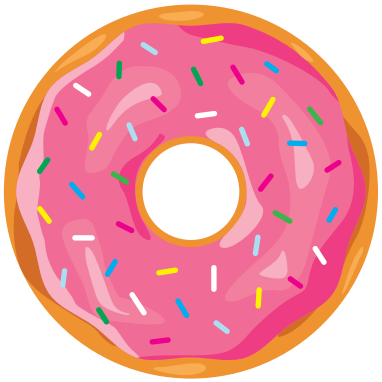

Cut a donut into sixths. How many pieces do you have?

Cut a donut into eights. How many pieces do you have?

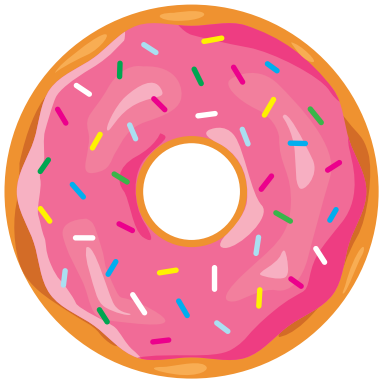

Cut a pizza into quarters and show a half

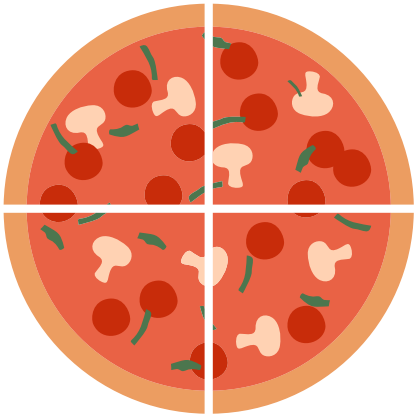

Cut a pizza into eights and show a half

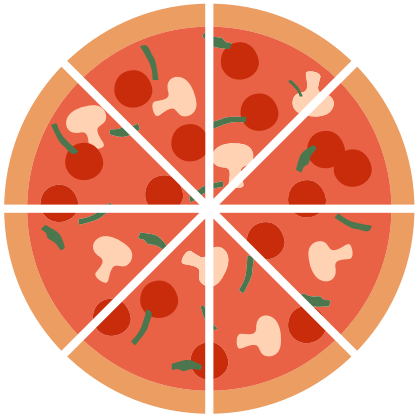

Cut a pizza into eights and show five eights

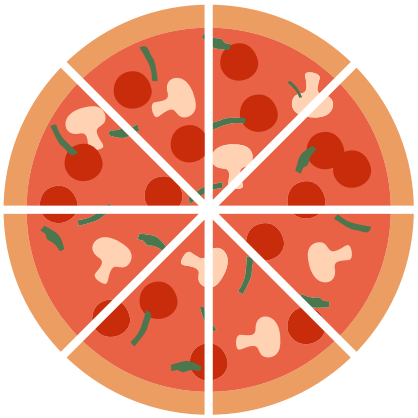

Cut a pizza into eights and show a quarter

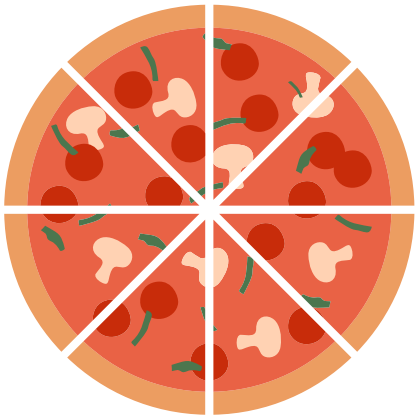

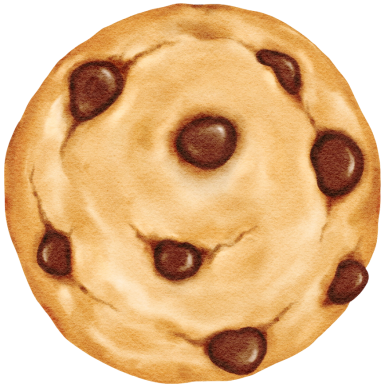

Cut a cookie into thirds. Cut another cookie into quarters. Which is bigger, 2 thirds or 2 quarters?

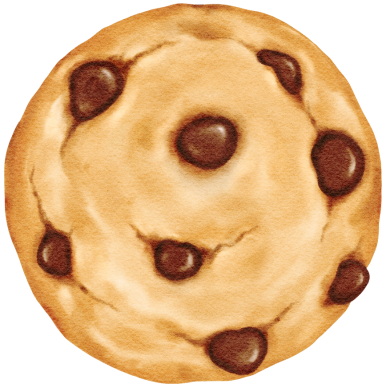

Cut a cookie into quarters. Cut another cookie into halves. What is bigger, 2 quarters or 1 half?

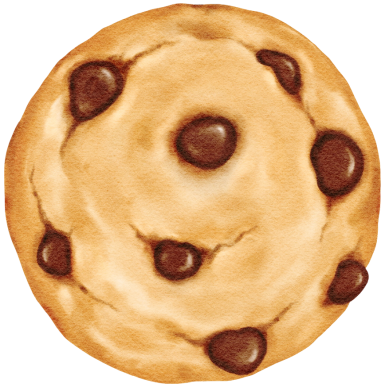

Cut a cookie into sixths. How many sixths equals one half?

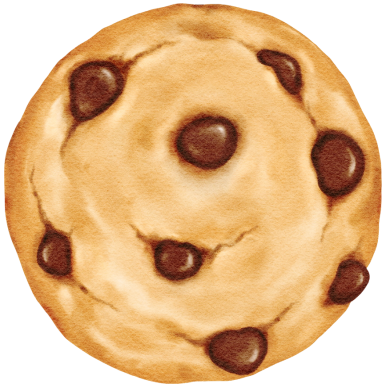

Cut a cookie into sixths. Cut another cookie into quarters. How many sixths equals 2 quarters?

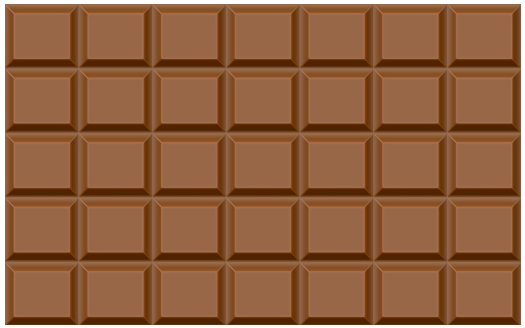

Break a bar of chocolate into quarters. What is 1 quarter plus 2 quarters?

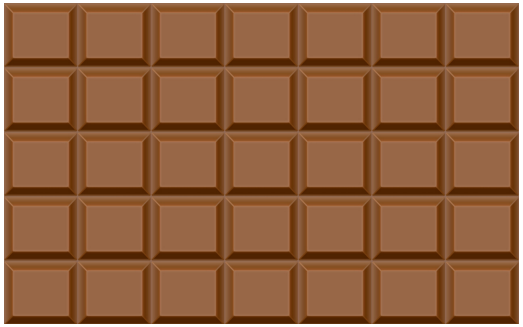

Break a bar of chocolate into eights. What is 2 eights plus 2 eigths? Can you say this in another way?

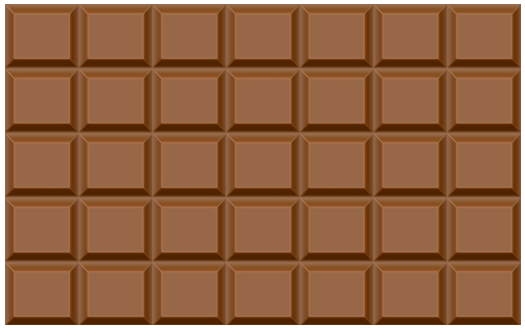

Break a bar of chocolate into half. Break one half into quarters. What is one half plus 2 quarters?

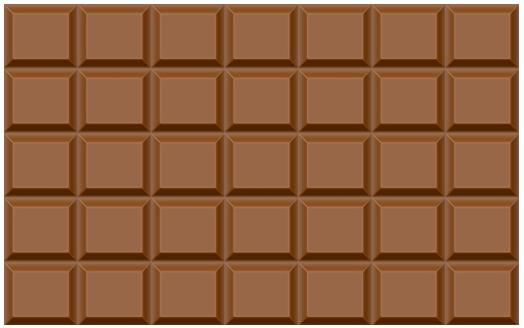

Break a bar of chocolate into eights. How many eights equals one quarter? How many equal one half?